Calculating angles on a straight line

1 Work out the sizes of the unknown angles.

a)

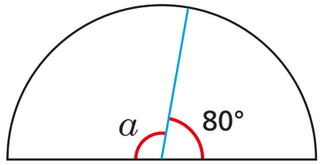

a = 100 °

b)

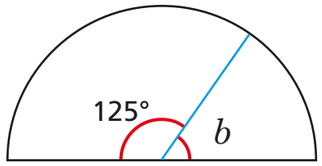

b = 55 °

c)

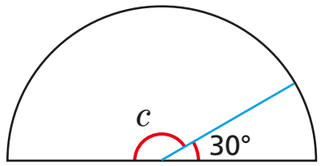

c = 150 °

d)

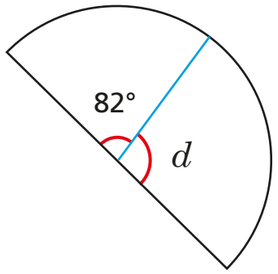

d = 98 °

e)

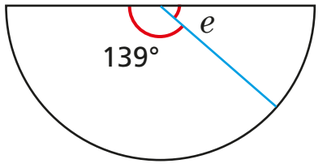

e = 41 °

f)

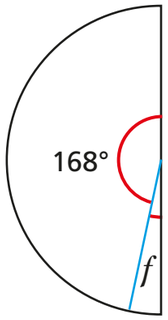

f = 12 °

2 Work out the size of the unknown angles.

a)

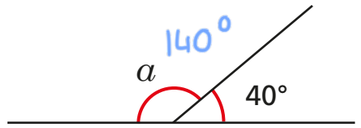

b)

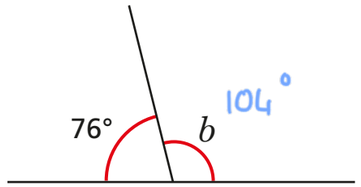

c)

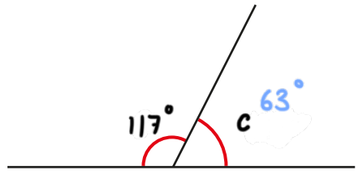

d)

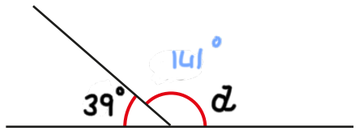

e)

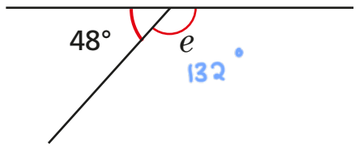

f)

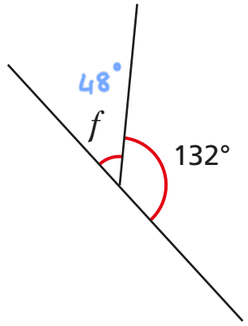

3

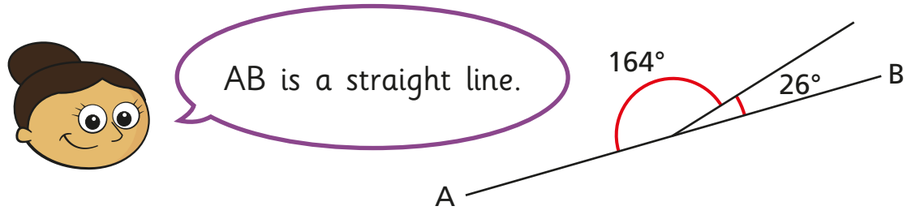

Dora draws two angles.

Do you agree with Dora? No

Explain your answer.

© White Rose Maths 2020

4 Work out the size of the unknown angles.

Show the steps in your working.

a)

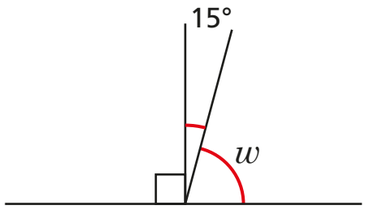

w = 75 °

c)

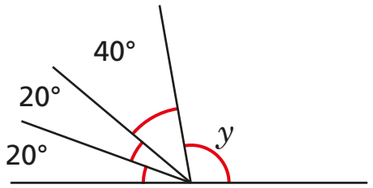

y = 100 °

b)

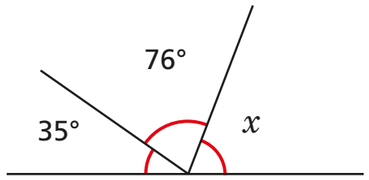

x = 69 °

d)

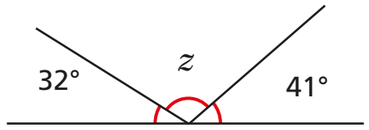

z = 107 °

5 Work out the sizes of the unknown angles.

a)

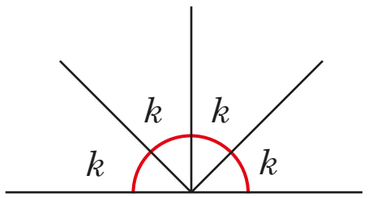

k = 45 °

b)

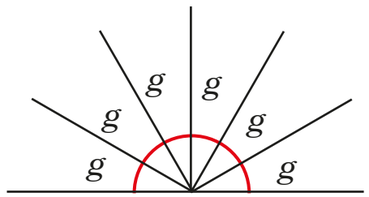

g = 30 °

6

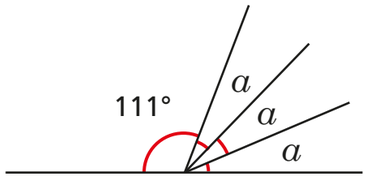

Work out the size of angle a.

a = 23 °

7

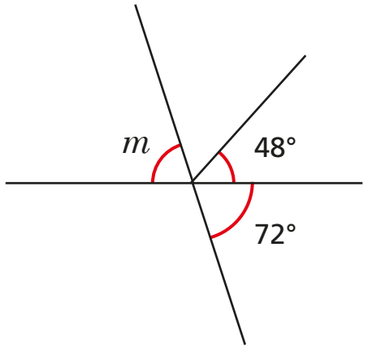

Work out the size of angle m.

Show all your working out.

m = 72 °

8

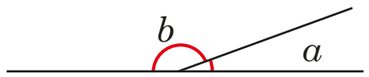

Two angles are marked.

Angle b is eight times the size of angle a.

What is the size of each angle?

a = 20 ° b = 160 °

© White Rose Maths 2020